Team Members: _____ _____ Date: _____

_____ _____

The dude map: How Americans refer to their bros

(http://qz.com/316906/the-dude-map-how-american-men-refer-to-their-bros/)
Created by Nikhil Sonnad, December 23, 2014, for *Quartz* website.
The data originally came from accessing Twitter feeds.

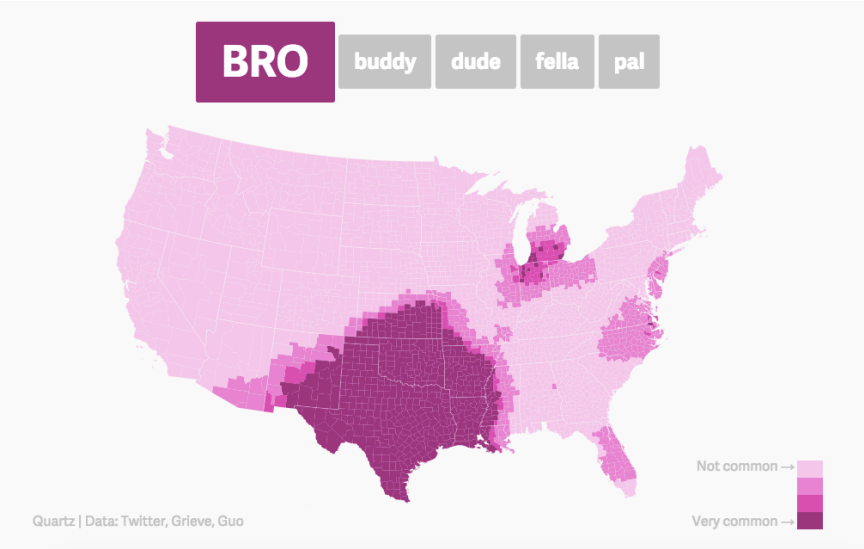

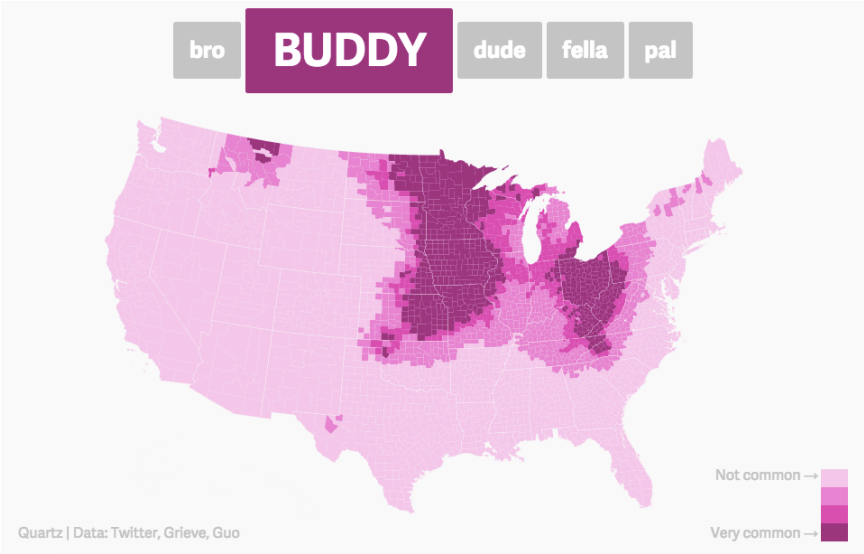

What statistical question(s) would you ask given the above graphics? Give 2 examples.

(1) _____

_____

(2) _____

_____

Version (a)

Team Members: _____ _____ Date: _____

_____ _____

The dude map: How Americans refer to their bros

(http://qz.com/316906/the-dude-map-how-american-men-refer-to-their-bros/)

Created by Nikhil Sonnad, December 23, 2014, for *Quartz* website.

The data originally came from accessing Twitter feeds.

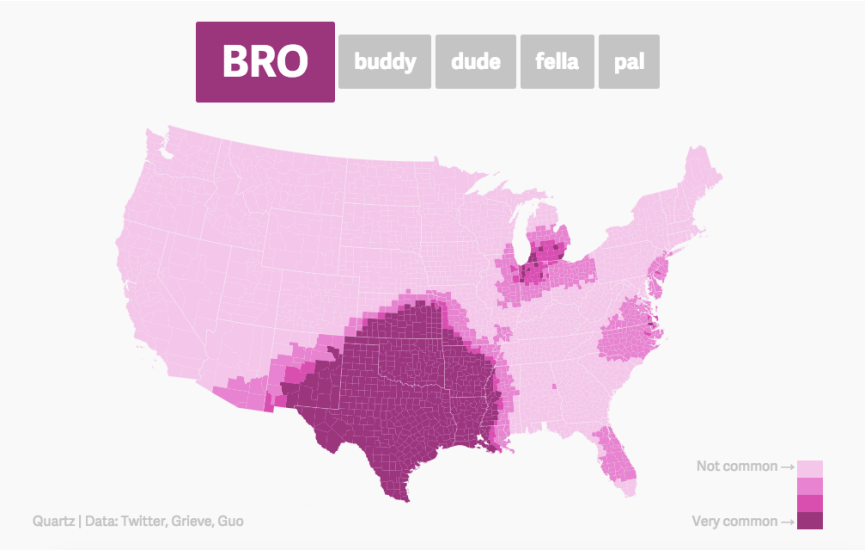

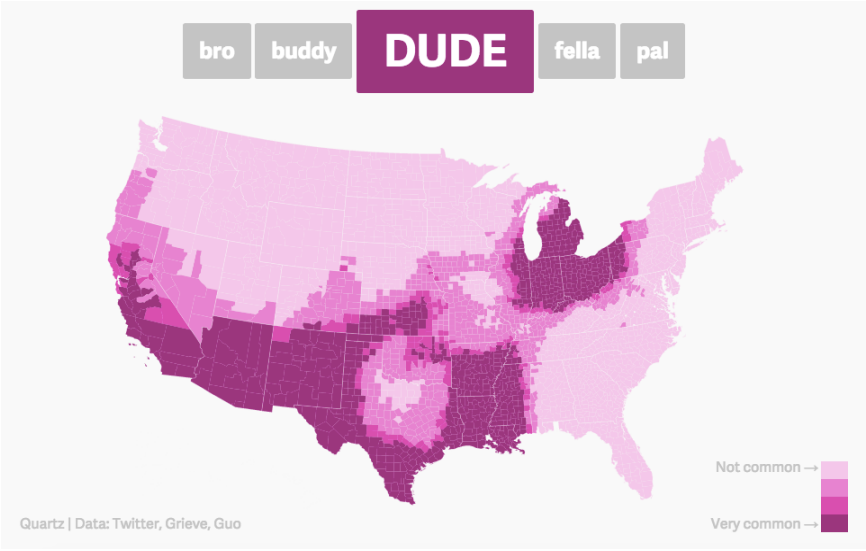

What statistical question(s) would you ask given the above graphics? Give 2 examples.

(1) _____

_____

(2) _____

_____

Version (b)

Team Members: _____ _____ Date: _____

_____ _____

The dude map: How Americans refer to their bros

(http://qz.com/316906/the-dude-map-how-american-men-refer-to-their-bros/)

Created by Nikhil Sonnad, December 23, 2014, for *Quartz* website.

The data originally came from accessing Twitter feeds.

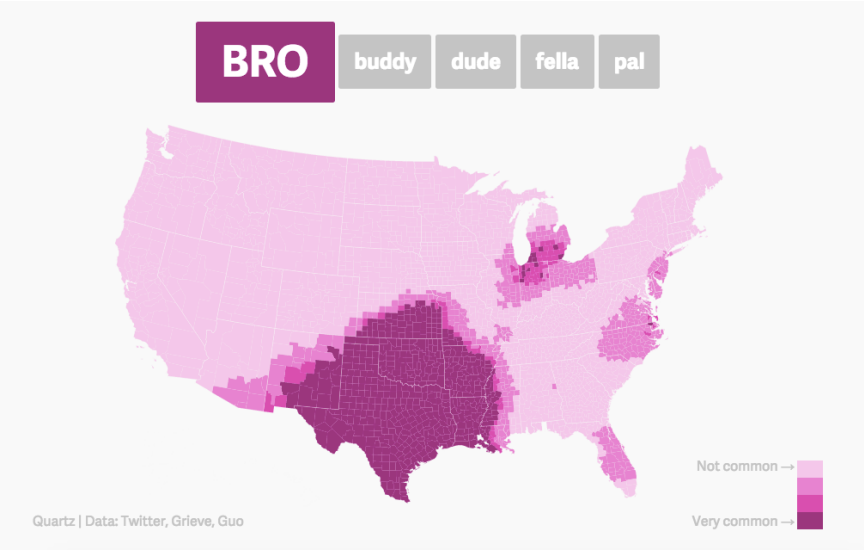

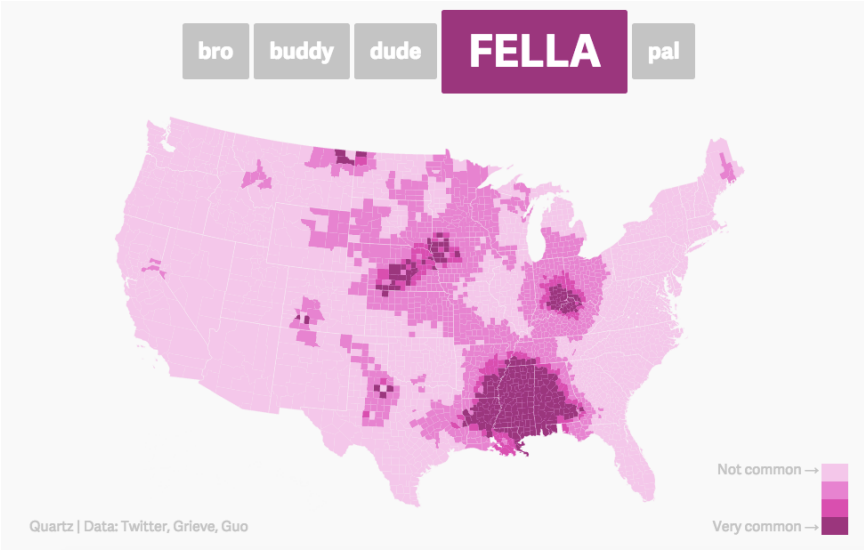

What statistical question(s) would you ask given the above graphics? Give 2 examples.

(1) _____

_____

(2) _____

_____

Version (c)

Team Members: _____ _____ Date: _____

_____ _____

The dude map: How Americans refer to their bros

(http://qz.com/316906/the-dude-map-how-american-men-refer-to-their-bros/)
Created by Nikhil Sonnad, December 23, 2014, for *Quartz* website.
The data originally came from accessing Twitter feeds.

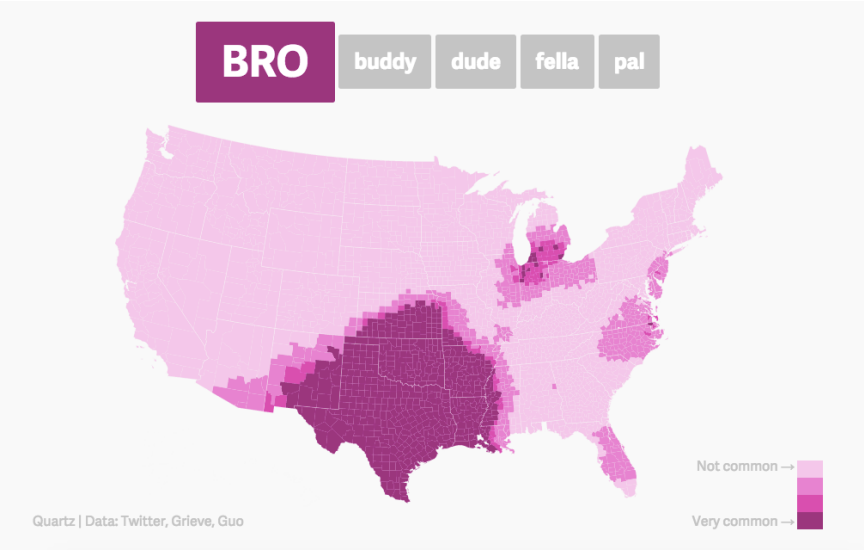

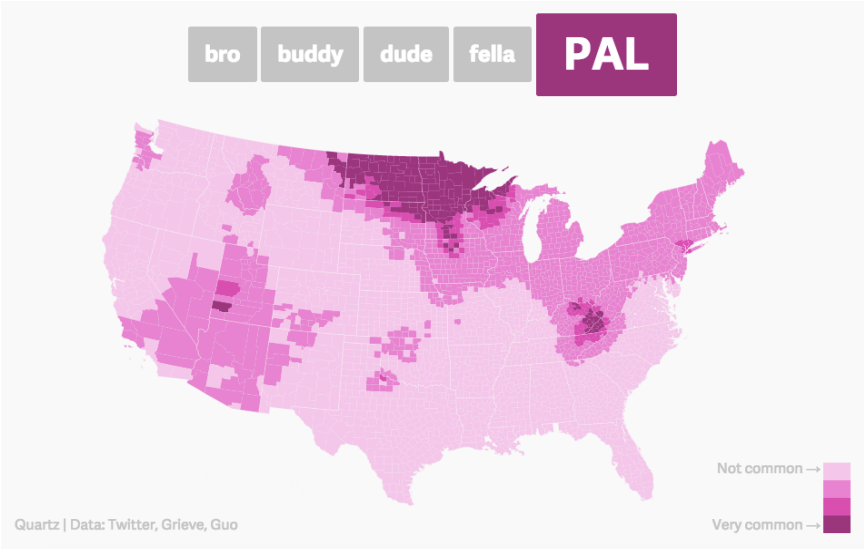

What statistical question(s) would you ask given the above graphics? Give 2 examples.

(1) _____

_____

(2) _____

_____

Version (d)

Team Members: _____ _____ Date: _____

_____ _____

The dude map: How Americans refer to their bros

(http://qz.com/316906/the-dude-map-how-american-men-refer-to-their-bros/)

Created by Nikhil Sonnad, December 23, 2014, for *Quartz* website.

The data originally came from accessing Twitter feeds.

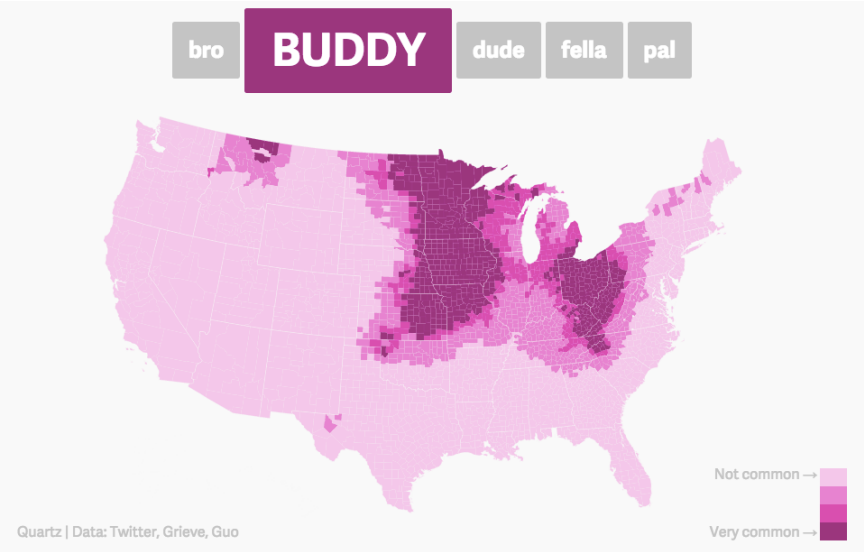

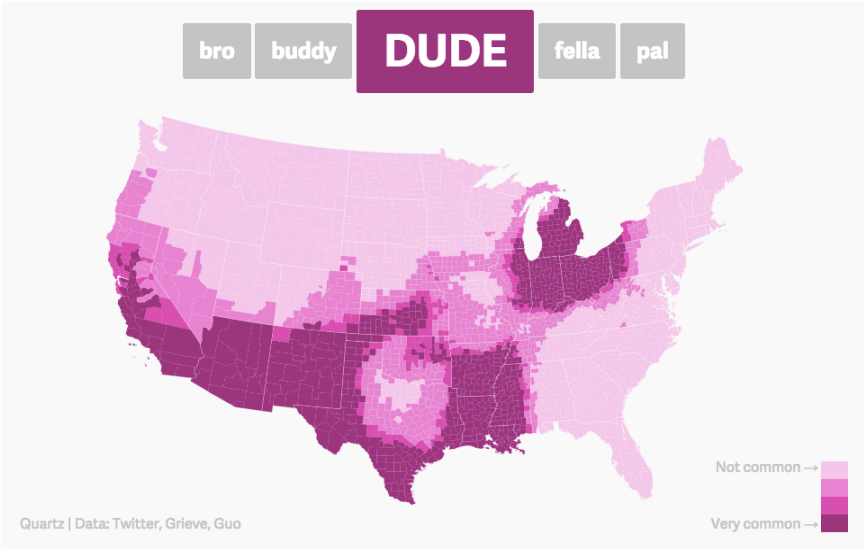

What statistical question(s) would you ask given the above graphics? Give 2 examples.

(1) _____

_____

(2) _____

_____

Version (e)

Team Members: _____ _____ Date: _____

_____ _____

The dude map: How Americans refer to their bros

(http://qz.com/316906/the-dude-map-how-american-men-refer-to-their-bros/)

Created by Nikhil Sonnad, December 23, 2014, for *Quartz* website.

The data originally came from accessing Twitter feeds.

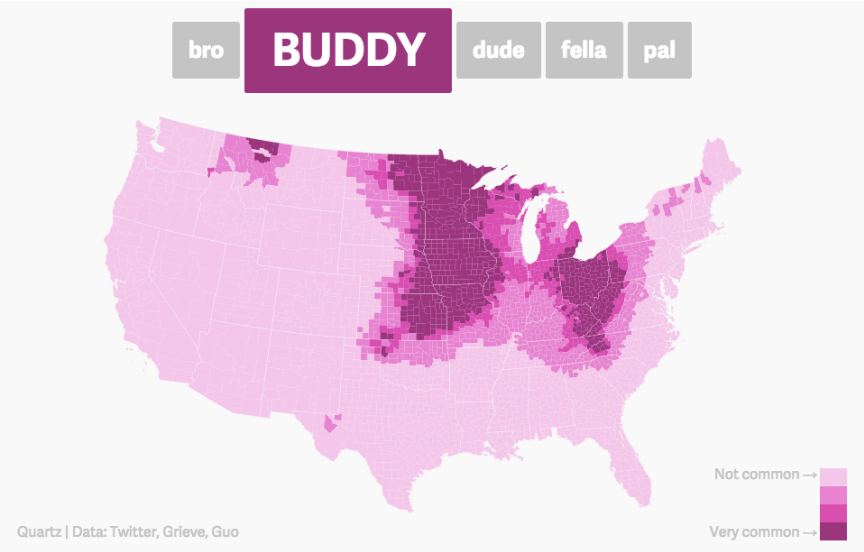

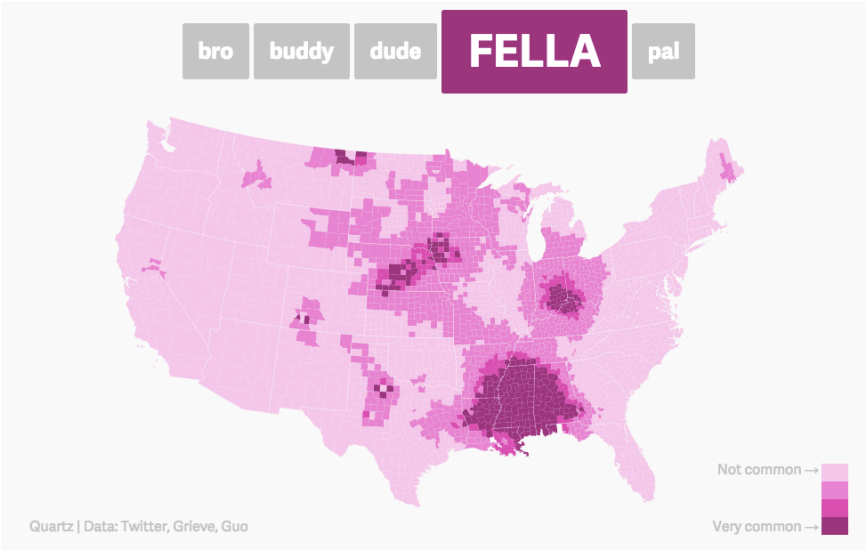

What statistical question(s) would you ask given the above graphics? Give 2 examples.

(1) _____

_____

(2) _____

_____

Version (f)

Team Members: _____ _____ Date: _____

_____ _____

The dude map: How Americans refer to their bros

(http://qz.com/316906/the-dude-map-how-american-men-refer-to-their-bros/)

Created by Nikhil Sonnad, December 23, 2014, for *Quartz* website.

The data originally came from accessing Twitter feeds.

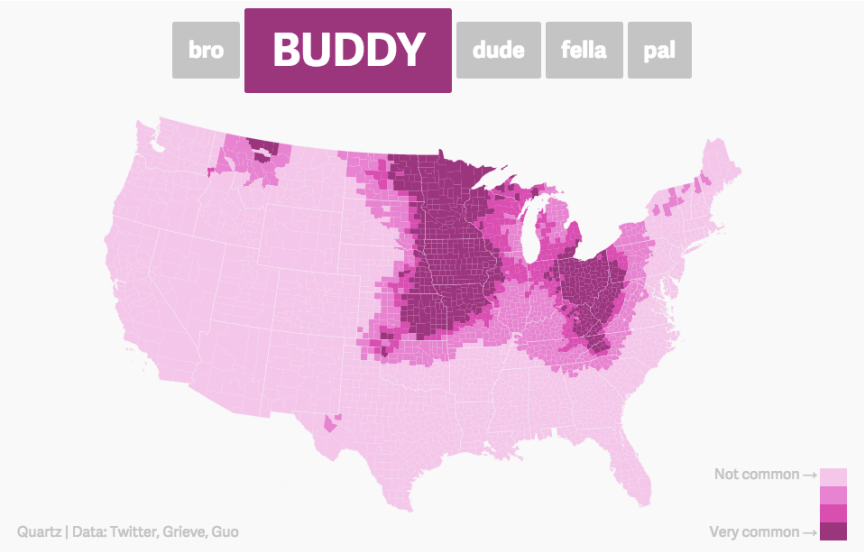

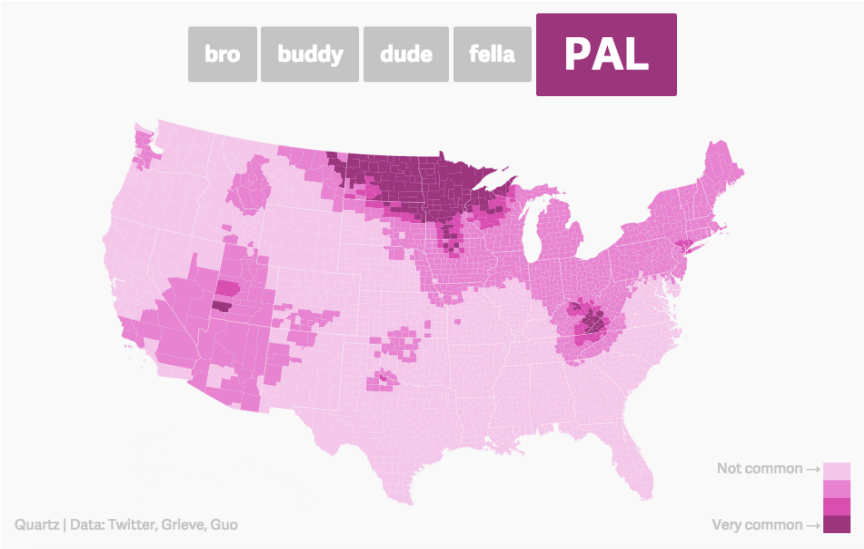

What statistical question(s) would you ask given the above graphics? Give 2 examples.

(1) _____

_____

(2) _____

_____

Version (g)

Team Members: _____ _____ Date: _____

_____ _____

The dude map: How Americans refer to their bros

(http://qz.com/316906/the-dude-map-how-american-men-refer-to-their-bros/)

Created by Nikhil Sonnad, December 23, 2014, for *Quartz* website.

The data originally came from accessing Twitter feeds.

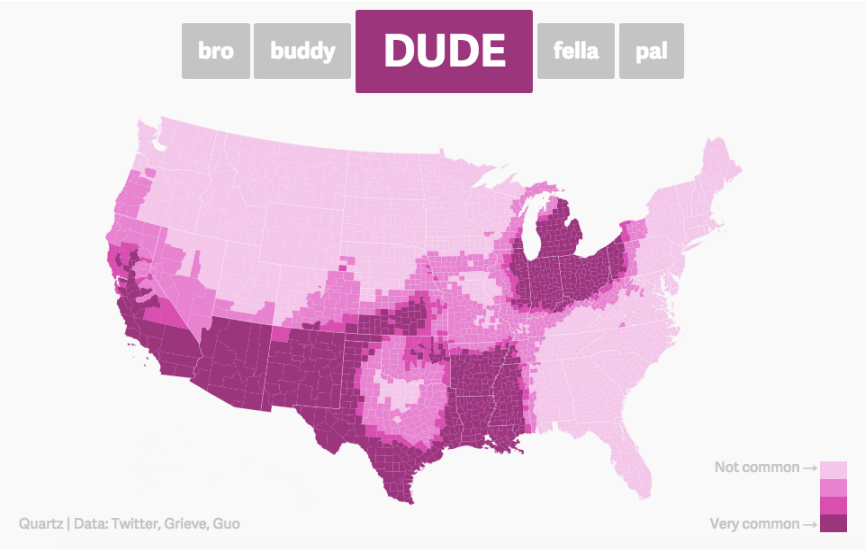

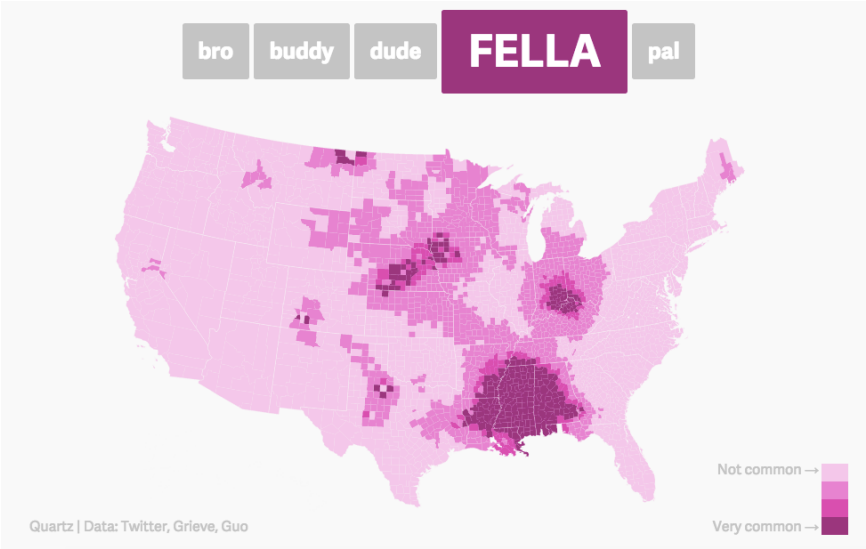

What statistical question(s) would you ask given the above graphics? Give 2 examples.

(1) _____

_____

(2) _____

_____

Version (h)

Team Members: _____ _____ Date: _____

_____ _____

The dude map: How Americans refer to their bros

(http://qz.com/316906/the-dude-map-how-american-men-refer-to-their-bros/)
Created by Nikhil Sonnad, December 23, 2014, for *Quartz* website.
The data originally came from accessing Twitter feeds.

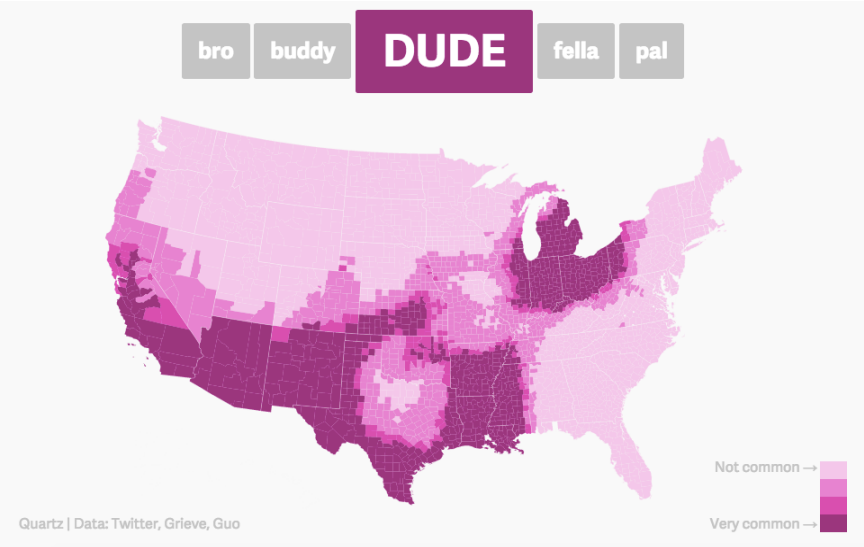

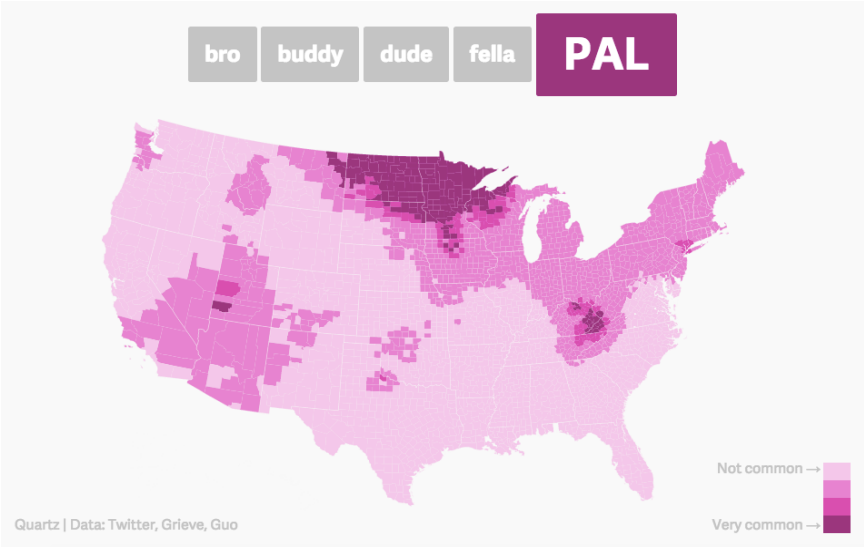

What statistical question(s) would you ask given the above graphics? Give 2 examples.

(1) _____

_____

(2) _____

_____

Version (i)

Team Members: _____ _____ Date: _____

_____ _____

The dude map: How Americans refer to their bros

(http://qz.com/316906/the-dude-map-how-american-men-refer-to-their-bros/)

Created by Nikhil Sonnad, December 23, 2014, for *Quartz* website.

The data originally came from accessing Twitter feeds.

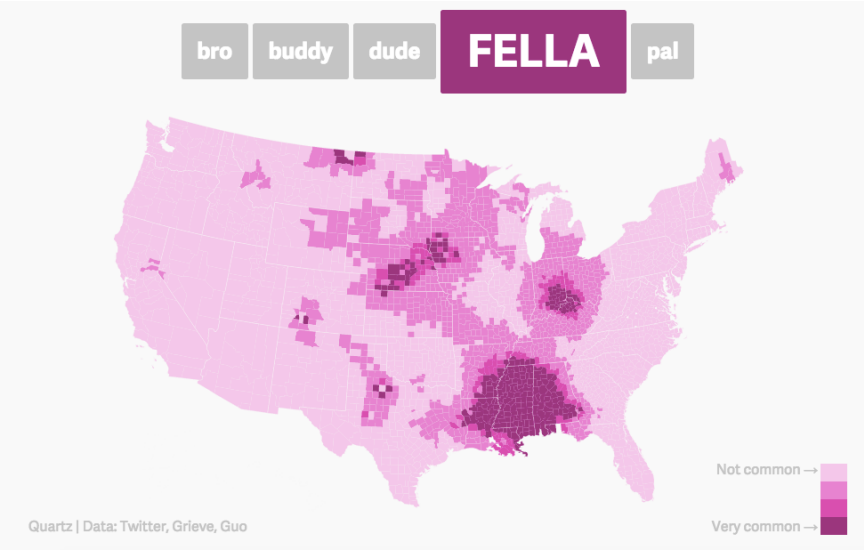

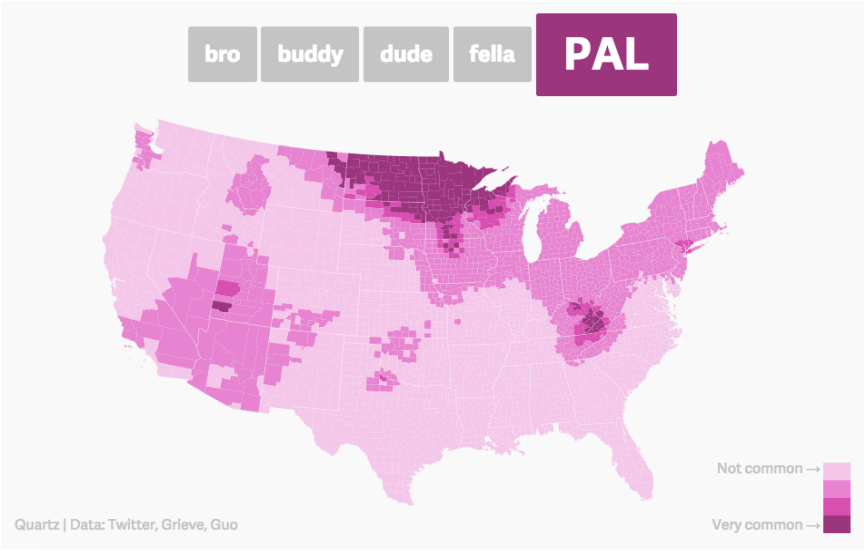

What statistical question(s) would you ask given the above graphics? Give 2 examples.

(1) _____

_____

(2) _____

_____

Version (j)